1) 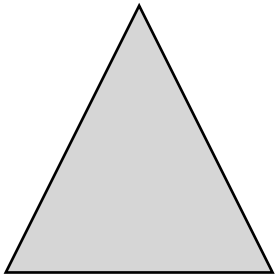	2) 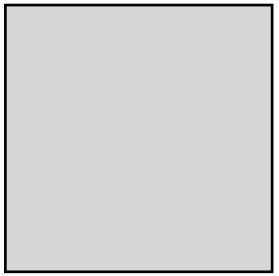	3) 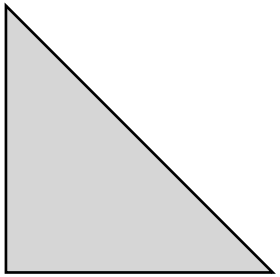
4) 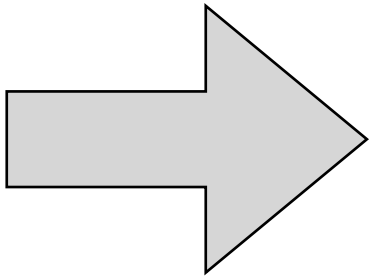	5) 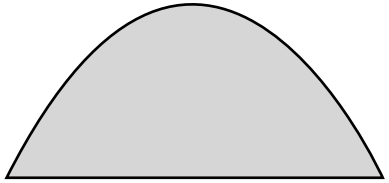	6) 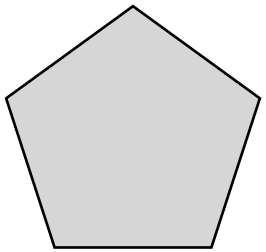
7) 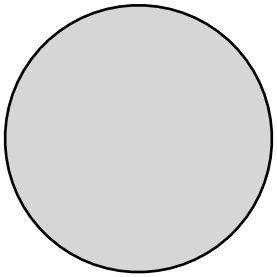	8) 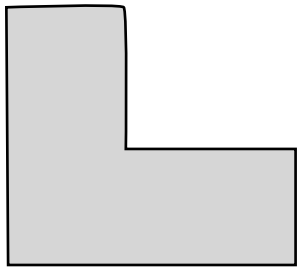	9) 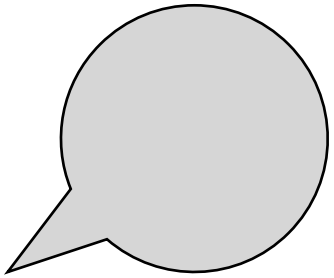
10) 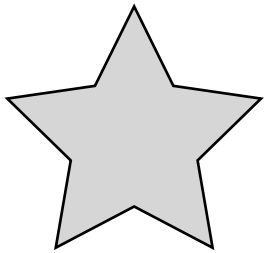	11) 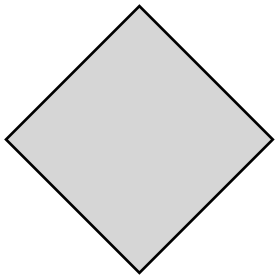	12) 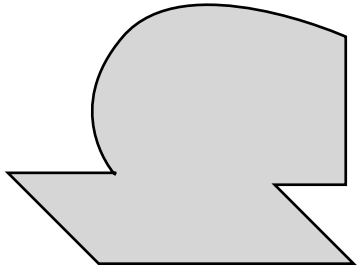

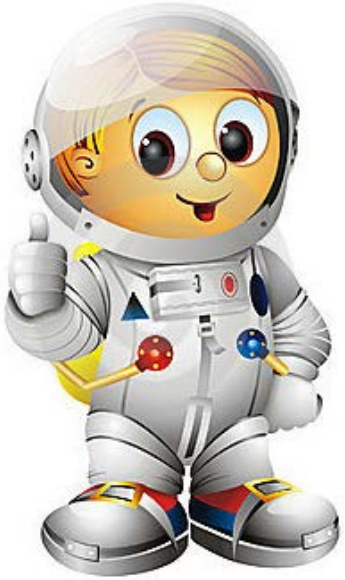

Can you count the right angles INSIDE these shapes?

Count the right angles and label the shapes to show how many there are.