NAME: CLASS: DATE:

SAFE 11 | WK: 7 | /10

1

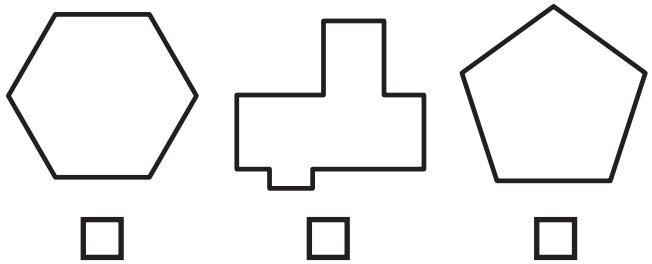

Tick the shape that is not symmetrical?

2

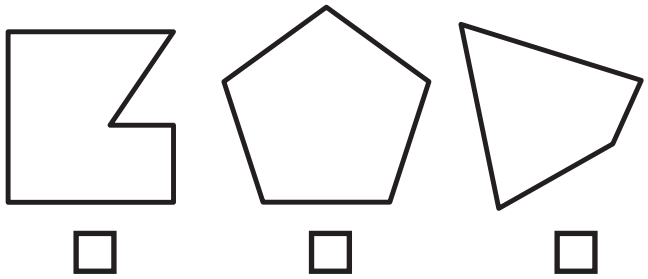

Which is the regular polygon?

3

1m = ____ cm

200cm = ____ m

4

1cm = ____ mm

40mm = ____ cm

5

1kg = ____ g

$\frac{3}{4}$ kg = ____ g

6

1L = ____ ml

4L = ____ ml

7

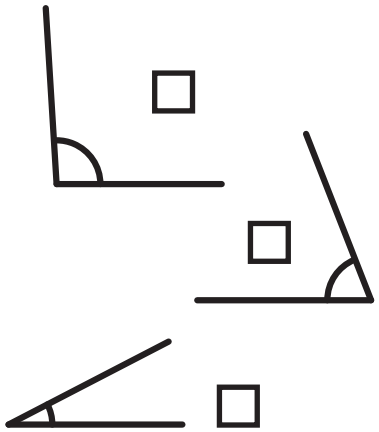

Tick the obtuse angle?

8

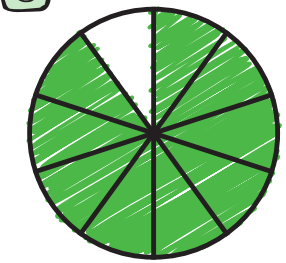

= . = ____

____ ____

9

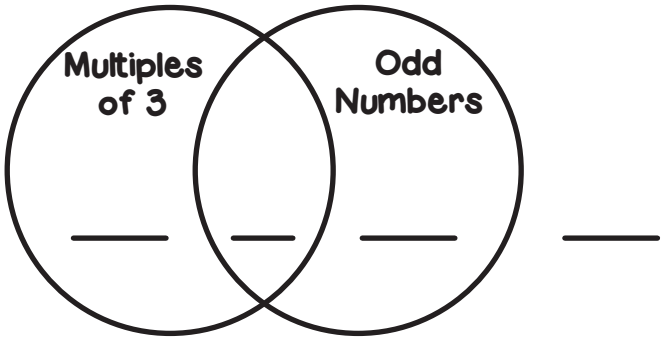

10

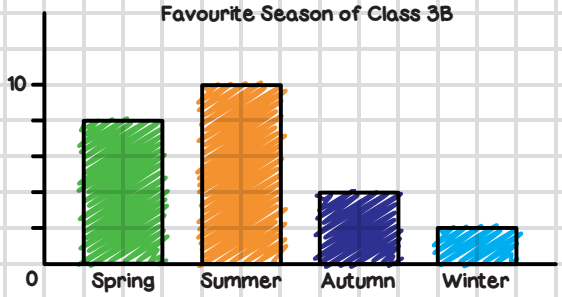

How many like spring?

MY LAST SCORE?! ..... HAVE I BEAT THAT?! .....

Big Maths BEAT THAT!

Andrell Education Ltd

The Big Maths SAFE Challenges!

ANSWERS

SAFE 11 | WK: 7 | /10

1

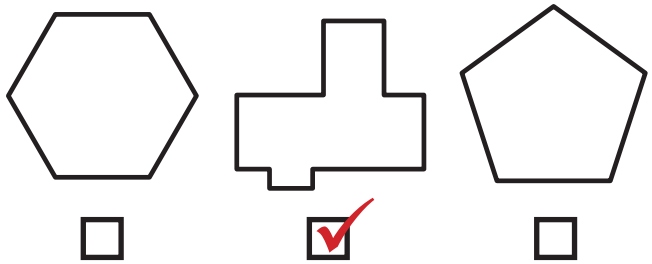

Tick the shape that is not symmetrical?

2

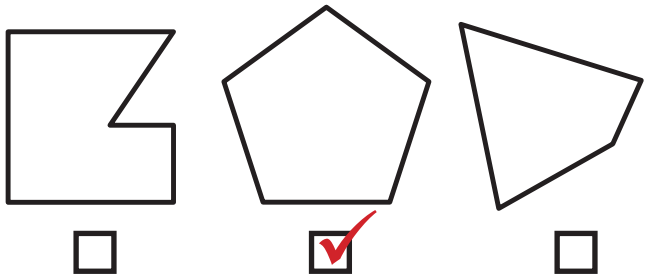

Which is the regular polygon?

3

1m = 100 cm

200cm = 2 m

4

1cm = 10 mm

40mm = 4 cm

5

1kg = 1000 g

$\frac{3}{4}$ kg = 750 g

6

1L = 1000 ml

4L = 4000 ml

7

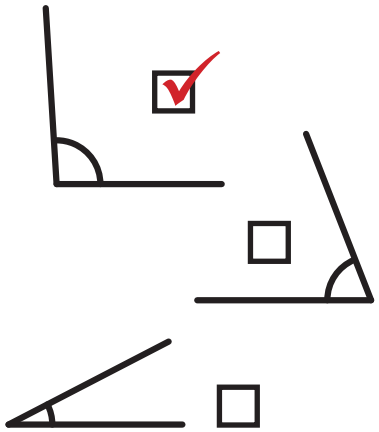

Tick the obtuse angle?

8

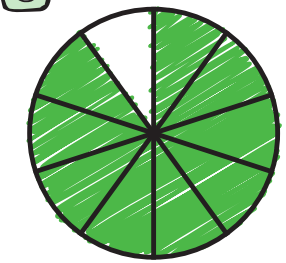

= 0.9 = $\frac{9}{10}$

9

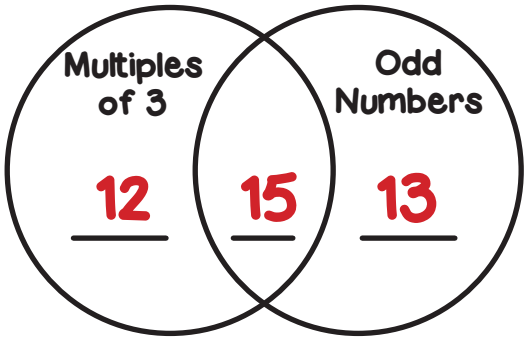

10

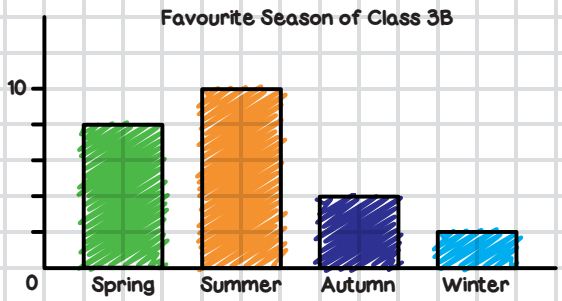

How many like spring? 8

MY LAST SCORE?! ..... HAVE I BEAT THAT?! .....

Andrell Education Ltd