1.

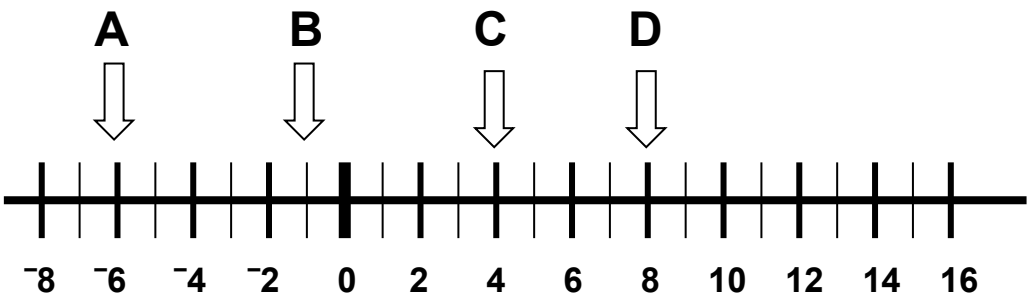

What numbers are the arrows pointing at?

2.

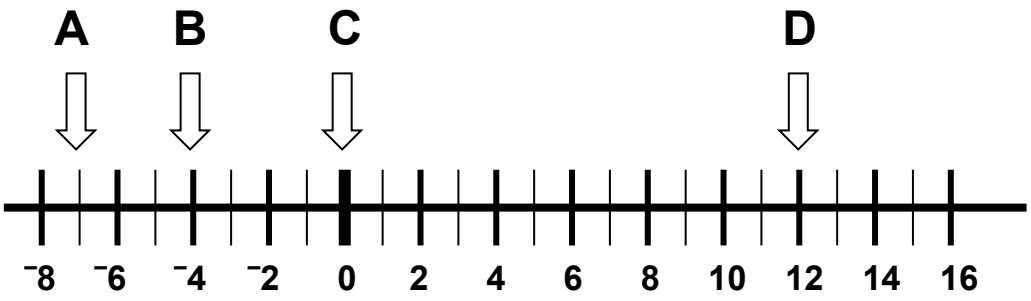

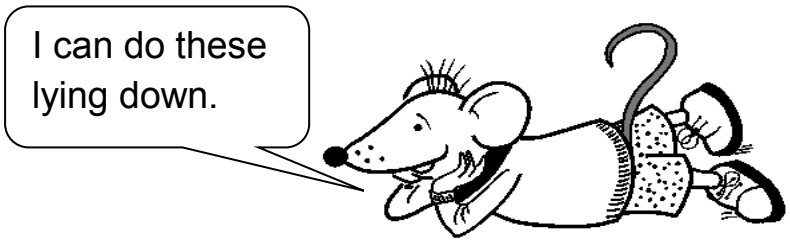

What numbers are the arrows pointing at?

3.

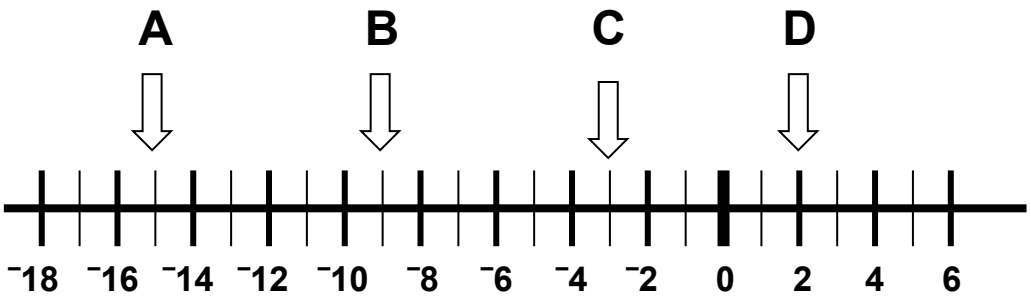

What numbers are the arrows pointing at?

Name:

1.

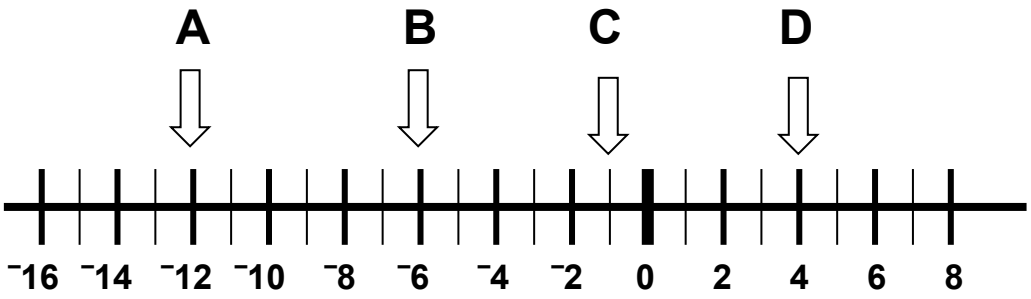

What numbers are the arrows pointing at?

2.

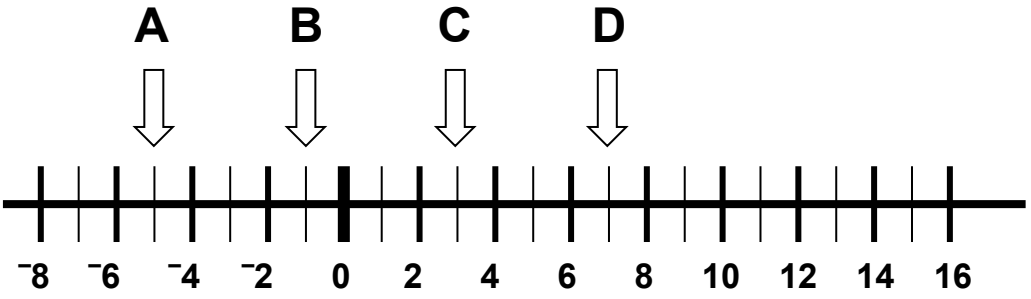

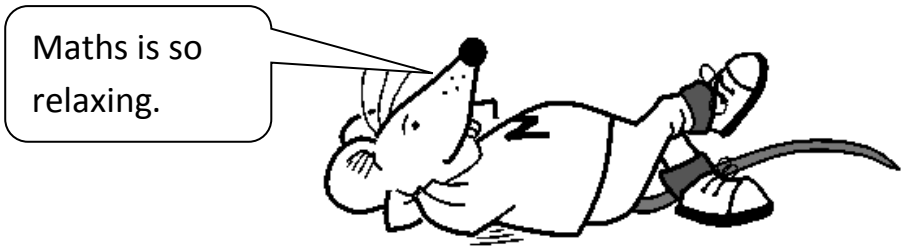

What numbers are the arrows pointing at?

3.

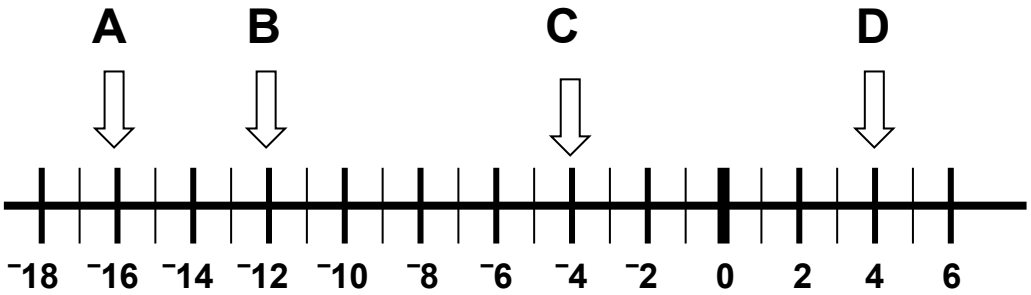

What numbers are the arrows pointing at?

Name:

1.

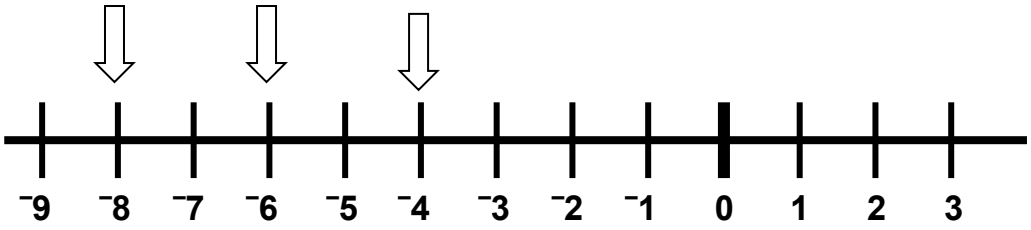

Put arrows on the even numbers. The first three have been done for you.

2.

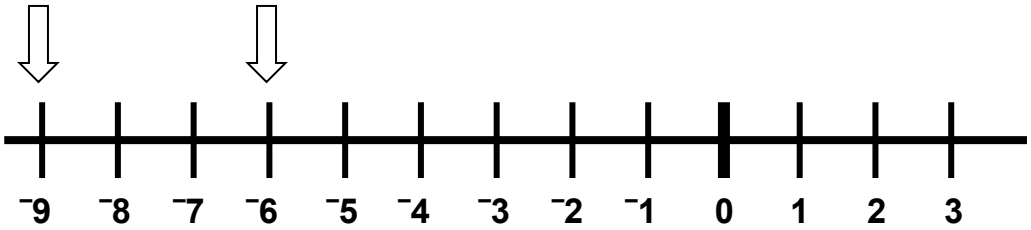

Put arrows on the three times table. The first two have been done for you.

3.

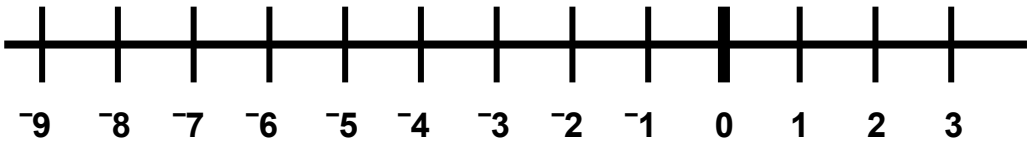

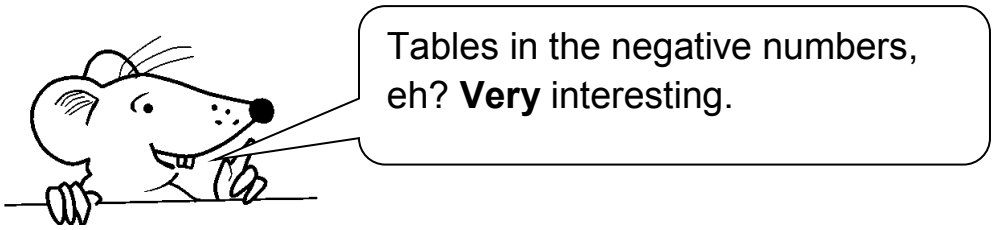

Put arrows on the four times table.

Name:

1.

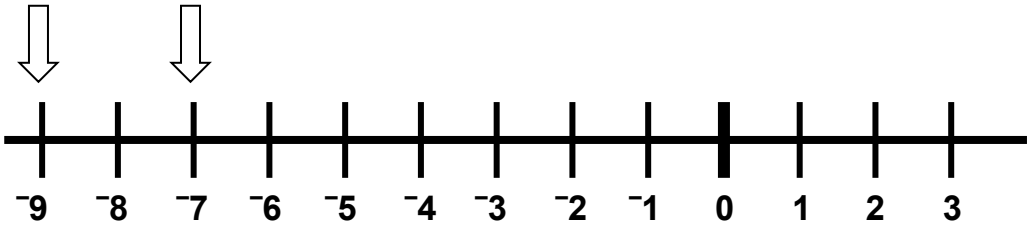

Put arrows on the odd numbers. The first two have been done for you.

2.

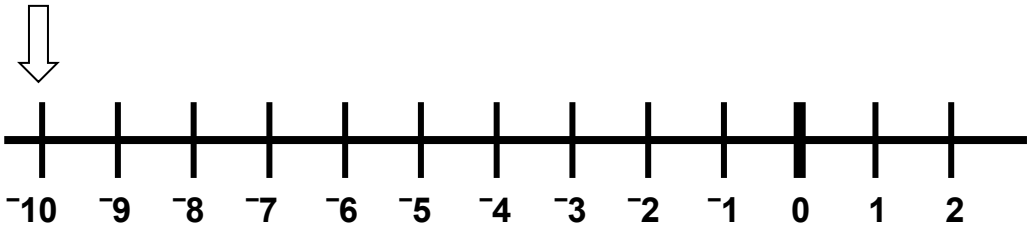

Put arrows on the five times table. The first one has been done for you.

3.

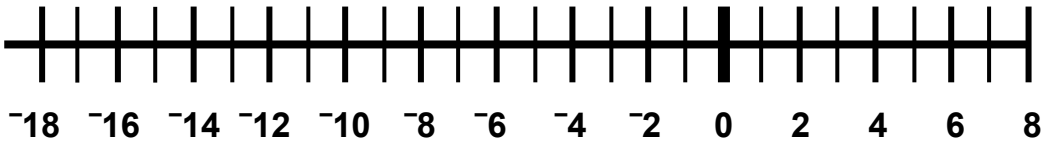

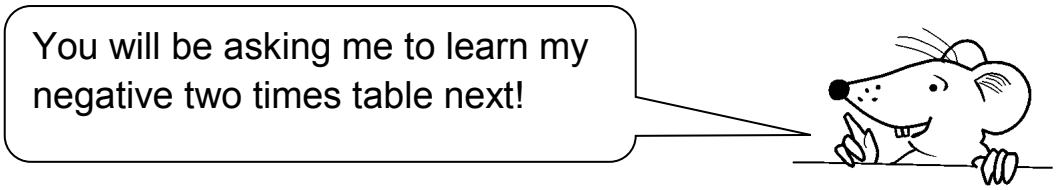

Put arrows on the seven times table.

Name:

Answers

Page 1

1. A –6, B –1 C 4 D 8
2. A –7, B –4 C 0 D 12
3. A –15, B –9 C –3 D 2

Page 2

1. A –12, B –6 C –1 D 4
2. A –5, B –1 C 3 D 7
3. A –16, B –12 C –4 D 4

Page 3

1. Arrows on –8, –6, –4, **–2, 0, 2**
2. Arrows on –9, –6, **–3, 0, 3**
3. Arrows on **–8, –4, 0**

Page 4

1. Arrows on –9, –7, **–5, –3, –1, 1, 3**
2. Arrows on –10, **–5, 0**
3. Arrows on **–14, –7, 0, 7**