Locating Mountains

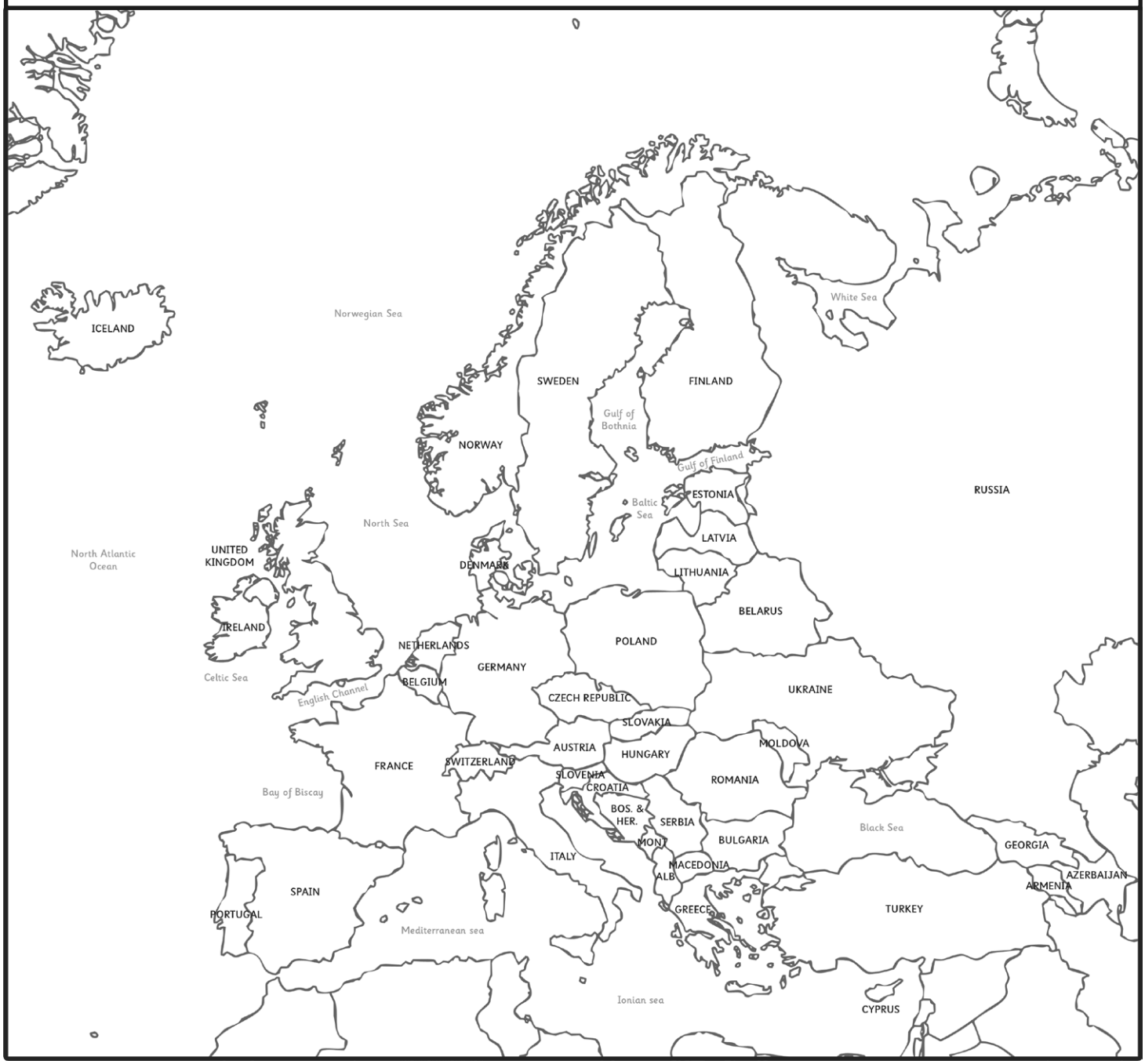

Use a map/atlas to label the following mountain ranges in Europe:
Pyrenees, Alps, Carpathians, Apennines, Urals, Balkan Mountains.

Locating Mountains **Answers**

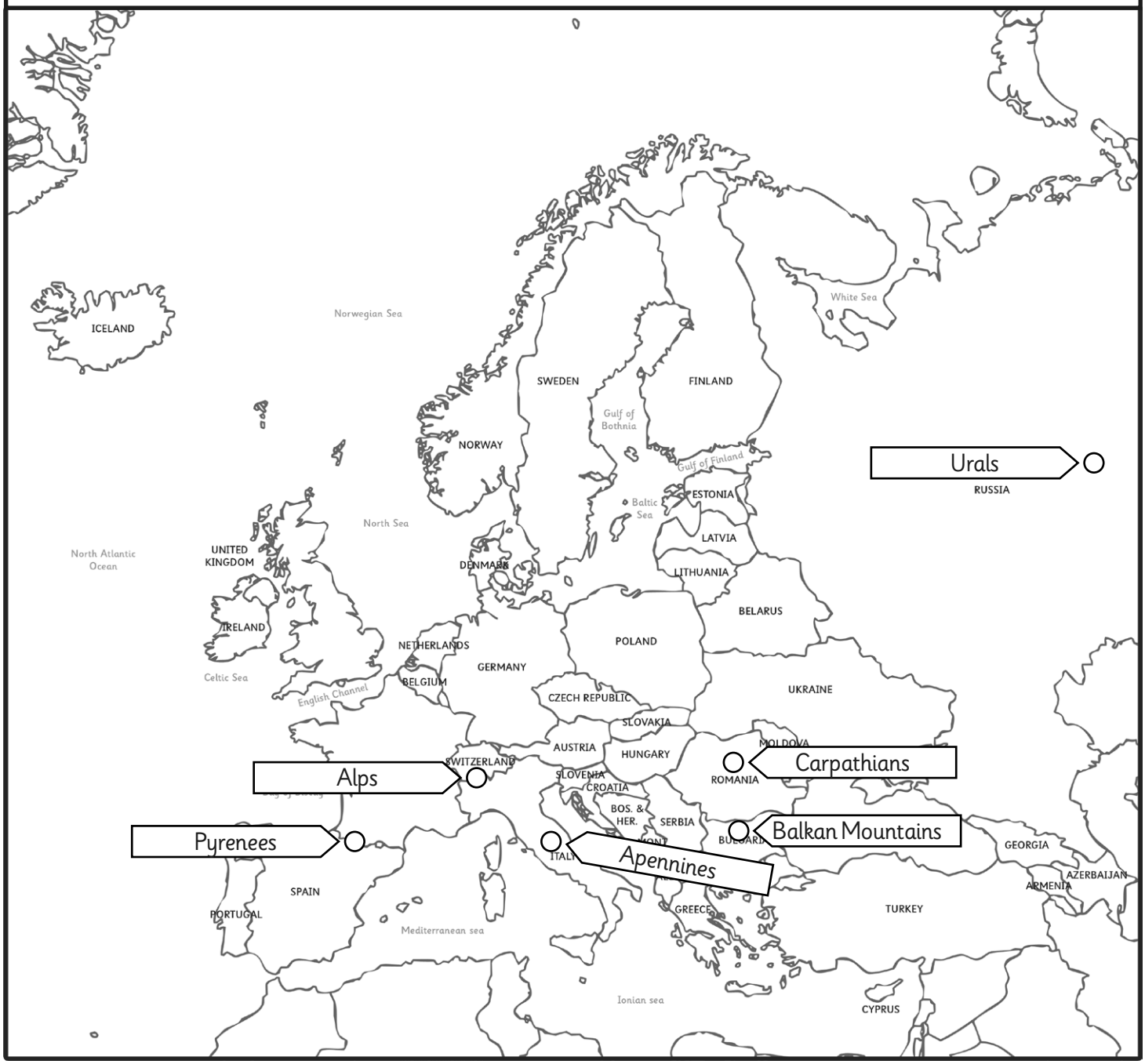

Use a map/atlas to label the following mountain ranges in Europe:
Pyrenees, Alps, Carpathians, Apennines, Urals, Balkan Mountains.

Locating Mountains

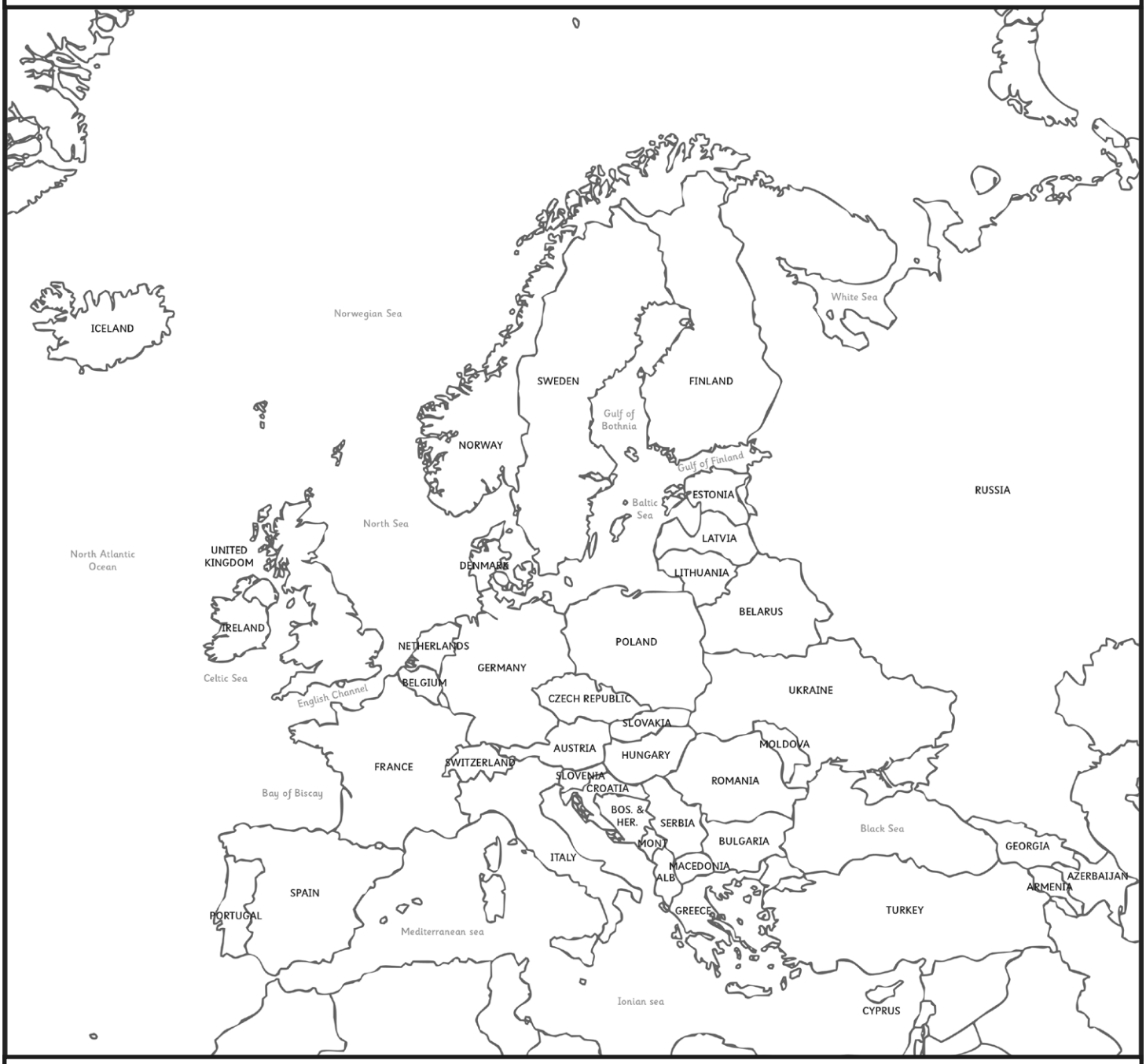

Use a map/atlas to label the following mountain ranges in Europe:
Pyrenees, Alps, Carpathians, Apennines, Urals, Balkan Mountains, Caucasus Mountains.

Extension Task:
Research where the highest peaks within Europe are located and label them on your map.

Locating Mountains **Answers**

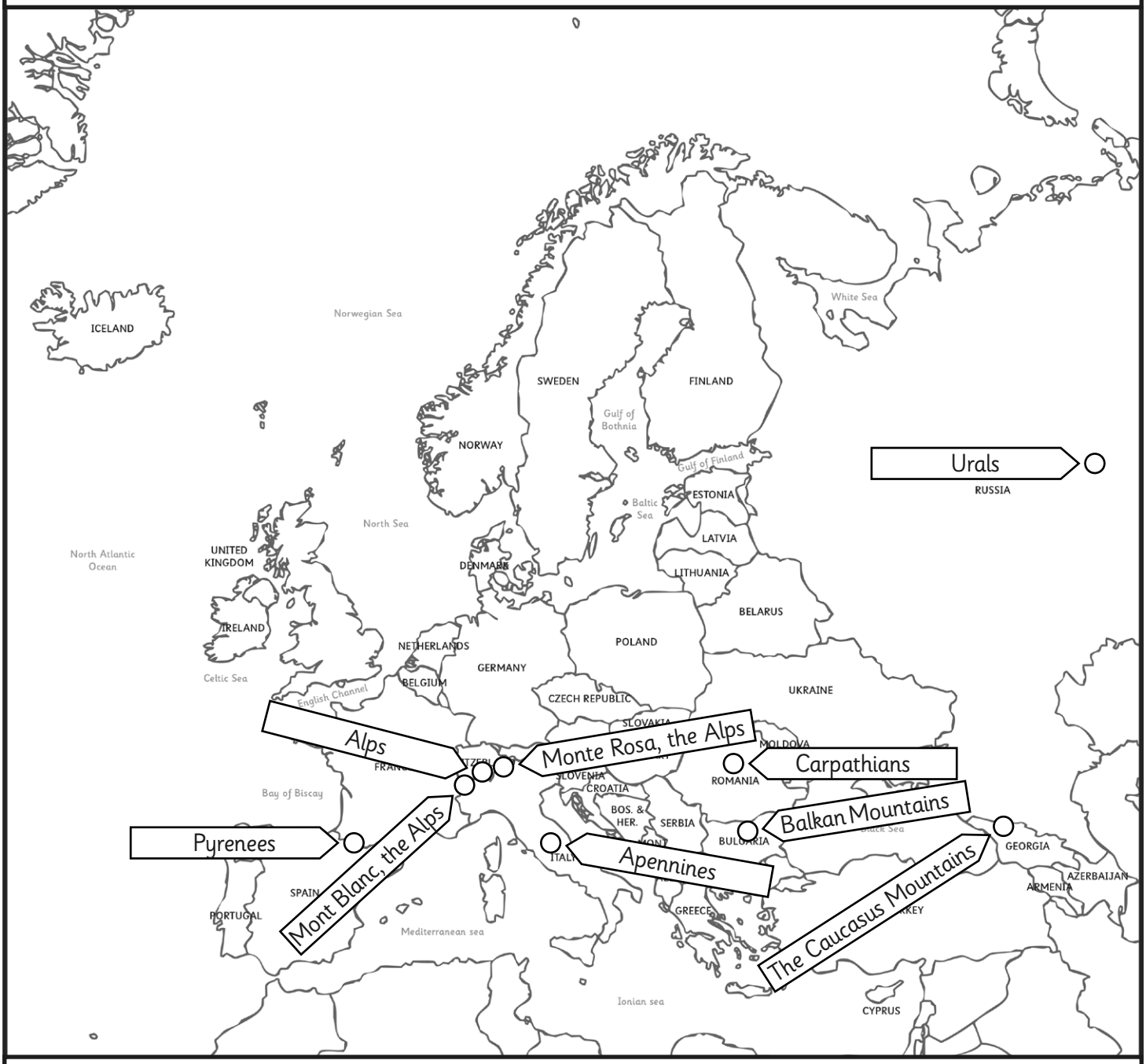

Use a map/atlas to label the following mountain ranges in Europe:
Pyrenees, Alps, Carpathians, Apennines, Urals, Balkan Mountains, Caucasus Mountains.

Extension Task:
Research where the highest peaks within Europe are located and label them on your map.

Locating Mountains

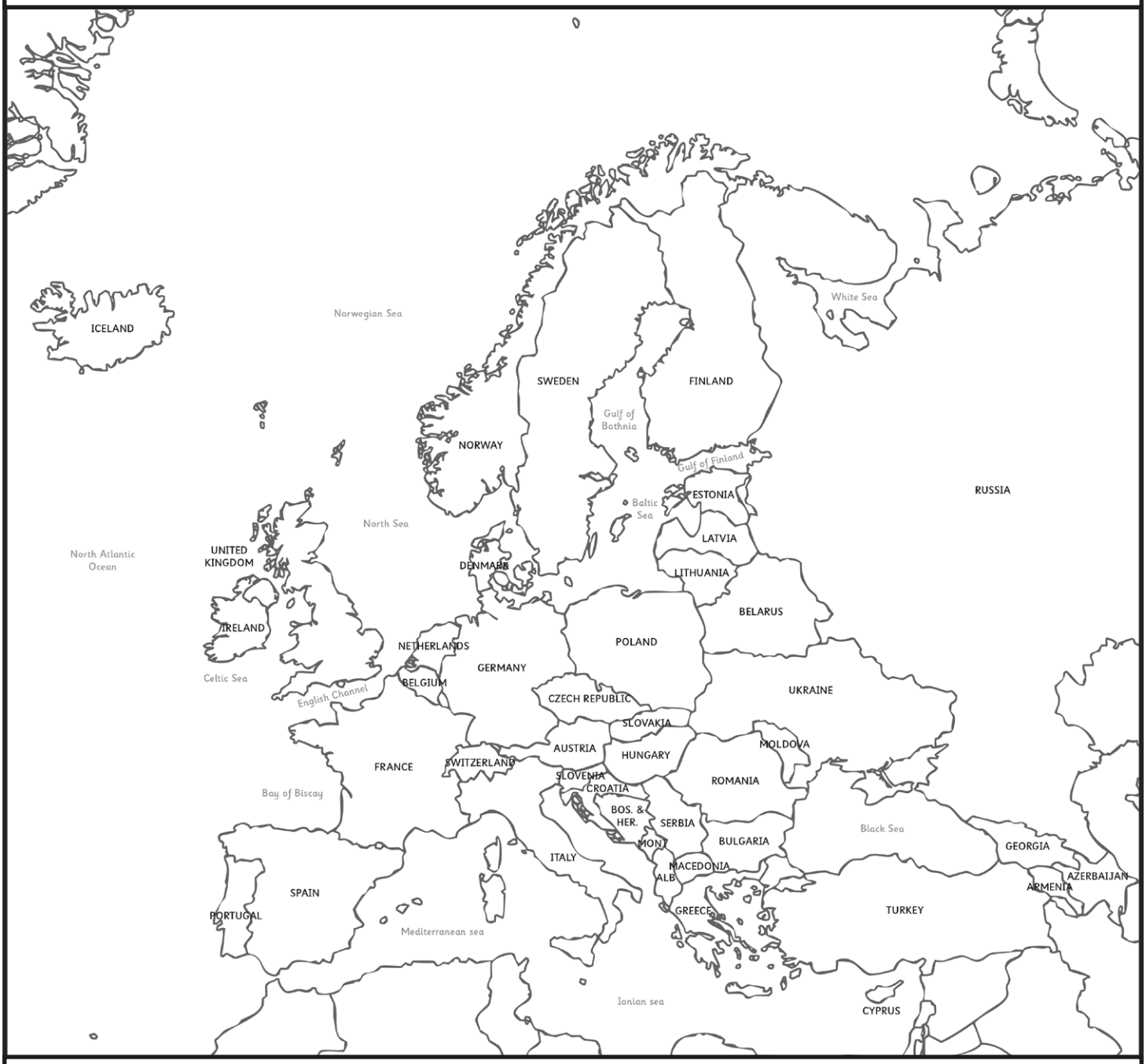

Use a map/atlas to label the following mountain ranges in Europe:
Pyrenees, Alps, Carpathians, Apennines, Urals, Balkan Mountains, Caucasus Mountains.

Extension Task:
Research where the highest peaks within Europe are located and label them on your map.

1. What colour are the mountains on your map?

_____

2. How high are the highest peaks in the mountains you labelled in the first part of the task?

Pyrenees _____

Alps _____

Carpathians _____

Apeninnes _____

Urals _____

Balkan Mountains _____

3. Rewrite your list from question 2 in ascending order:

4. Fill in the table below using a map to get the information.

Mountain Area	Continent	Mountain Name	Height in metres
Andes Mountain		Anconcagua	
	North America		4399
		Mount Everest	
Pyrenees		Pic De Aneto	
Alps			4807
Great Dividing Range	Australasia		2209
		Mount Elbrus	
Ethiopian Highlands			4307

Locating Mountains **Answers**

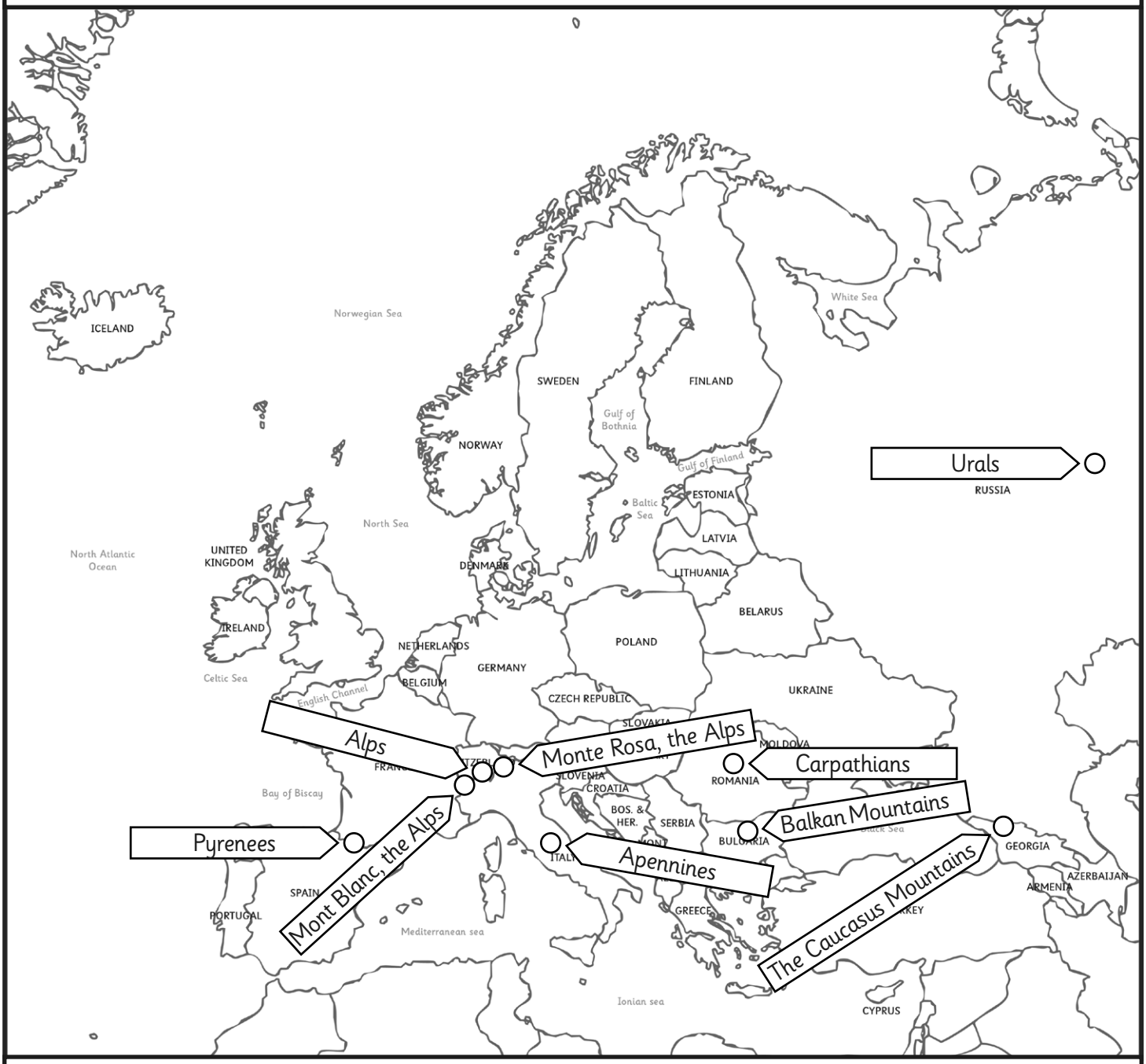

Use a map/atlas to label the following mountain ranges in Europe:
Pyrenees, Alps, Carpathians, Apennines, Urals, Balkan Mountains, Caucasus Mountains.

Extension Task:
Research where the highest peaks within Europe are located and label them on your map.

1. What colour are the mountains on your map?

_____

2. How high are the highest peaks in the mountains you labelled in the first part of the task?

Pyrenees	Pic De Aneto 3404m
Alps	Mont Blanc 4810m
Carpathians	Gerlachovský štít 2655m
Apeninnes	Corno Grande 2912m
Urals	Mount Narodnaya 1894m
Balkan Mountains	Musala 2925m

3. Rewrite your list from question 2 in ascending order:

Mount Narodnaya 1894m	Gerlachovský štít 2655m	Corno Grande 2912m	Musala 2925m	Pic De Aneto 3404m

4. Fill in the table below using a map to get the information.

Mountain Area	Continent	Mountain Name	Height in metres
Andes Mountain	**South America**	Anconcagua	**6962m**
Rocky Mountains	North America	**Mount Massive**	4938m
The Himalayas	**Asia**	Mount Everest	**8850m**
Pyrenees	**Europe**	Pic De Aneto	**3404m**
Alps	**Europe**	Mont Blanc	4807m
Great Dividing Range	Australasia	**Mount Townsend**	2209m
The Caucasus Mountains	**Russia**	Mount Elbrus	**5642m**
Ethiopian Highlands	**Africa**	**Mount Batu**	4307m